RAHASIA

PEMERIKSA:_____ |_|_|_| **IDRT :** |_|_|_|_|_|_|_|_|_|_|

PEWAWANCARA:_____ |_|_|_|

SURVAI ASPEK KEHIDUPAN RUMAH TANGGA INDONESIA TIMUR

2012

PENGUKURAN PERKEMBANGAN LOGIKA
(EK1)

NO. URUT ART

COV1. NAMA RESPONDEN: _____ |_|_|

COV3. Umur Responden : |_|_| **Tahun**

COV5. Jenis Kelamin : **1. Laki-laki**
3. Perempuan

COV7. Umur 7-14 tahun.....1

WAWANCARA	
TANGGAL:	|_|_|/|_|_|/|_|_|_| TANGGAL/BULAN/TAHUN
JAM MULAI:	|_|_|/|_|_| JAM/MENIT
JAM BERAKHIR:	|_|_|/|_|_| JAM/MENIT

C3. Hasil pengukuran:

1.Selesai
2.Tidak Lengkap
3.Tidak menjawab |_|_____

Kode C3:
1. Menolak
2. Tidak bisa baca
3. Kemampuan logika rendah
4. Tidak cukup waktu
5. Orang dewasa dijawab oleh proksi
6. Lainnya_____
7. Tidak dapat dihubungi

CATAN PEWAWANCARA:
CARA MENJAWAB: LINGKARILAH PILIHAN YANG TEPAT CONTOH

EK0

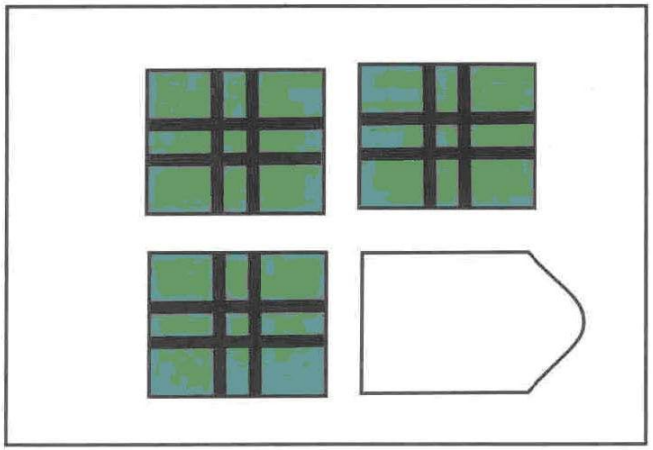

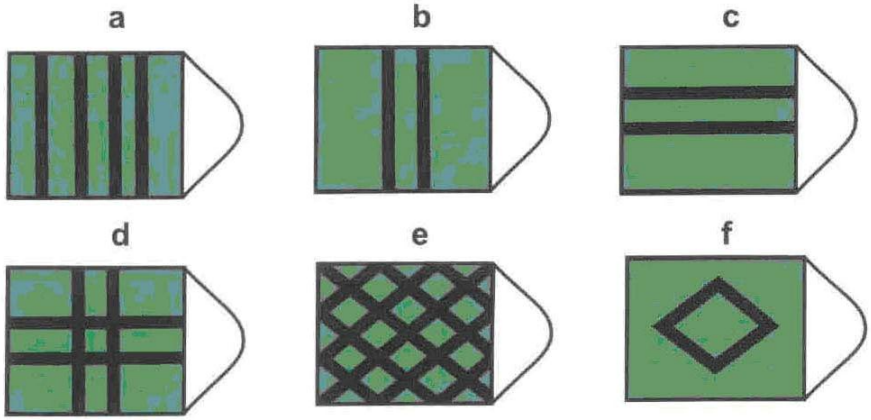

EK1

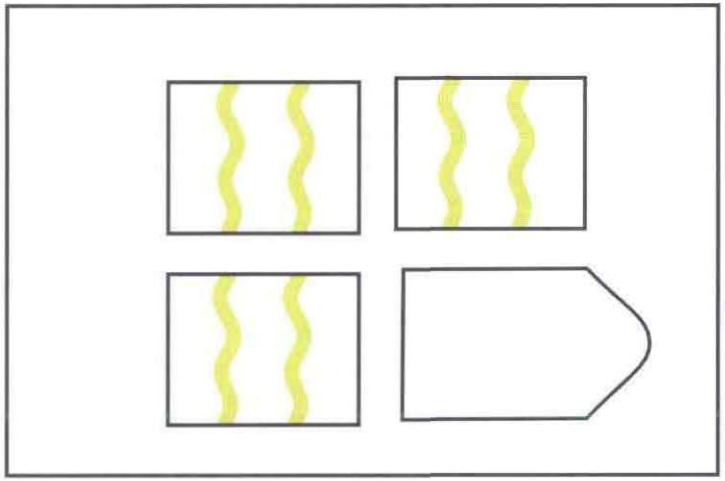

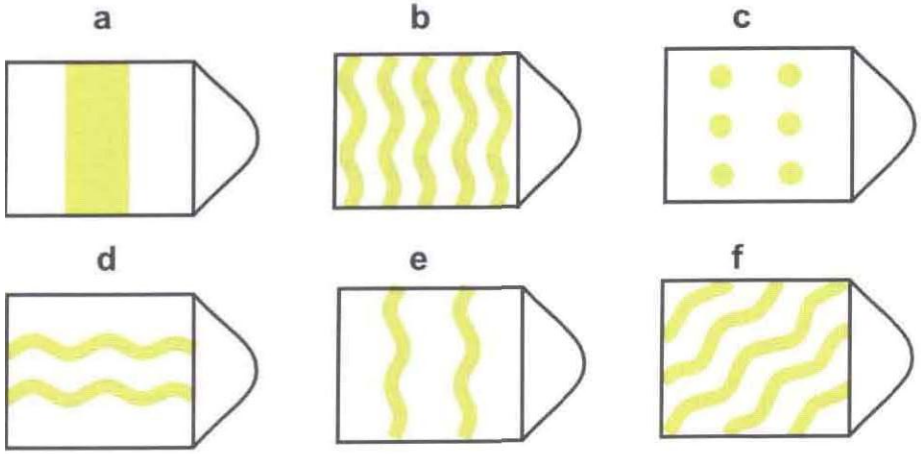

EK2

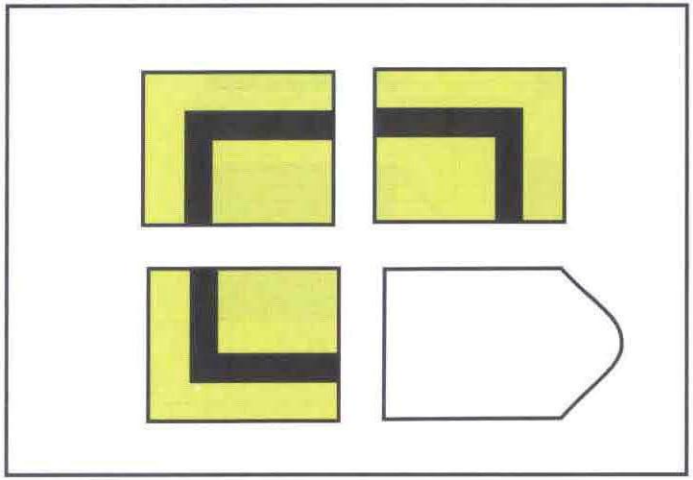

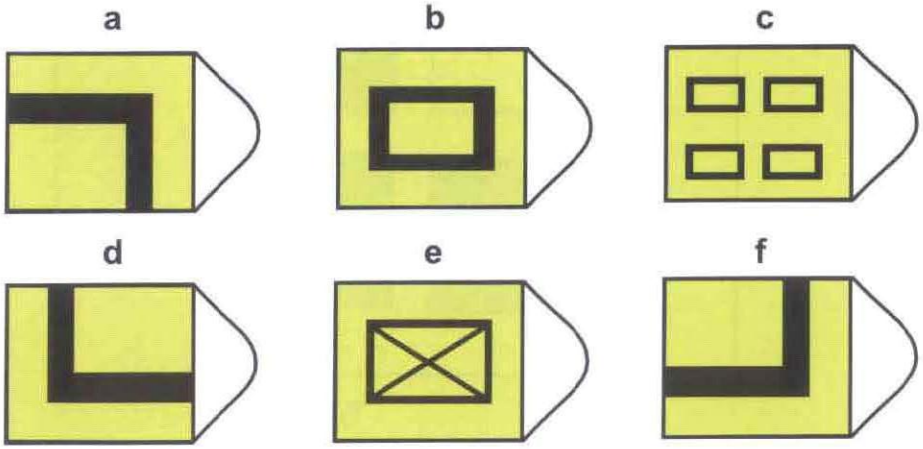

EK3

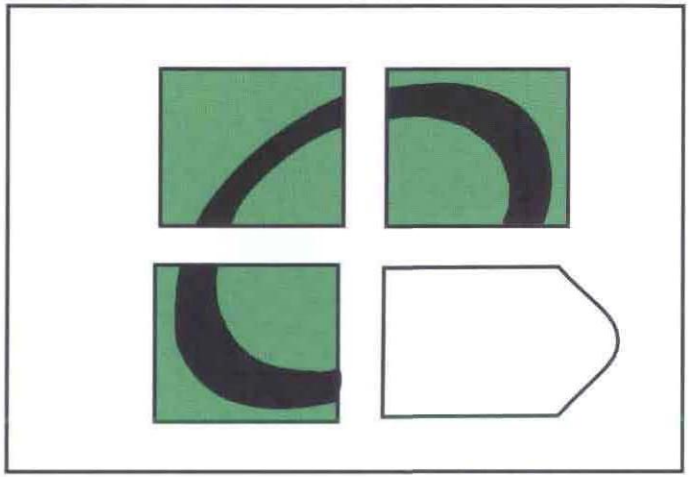

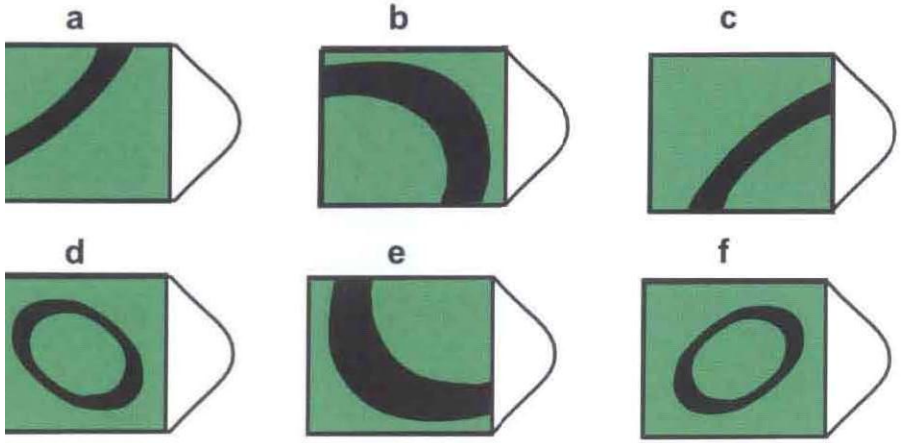

EK4

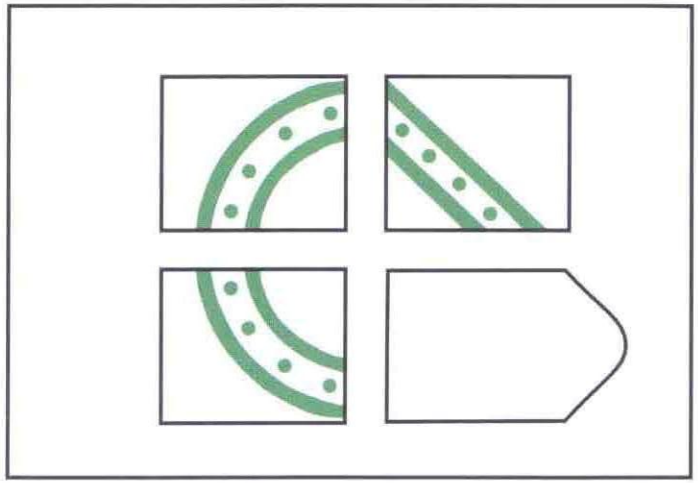

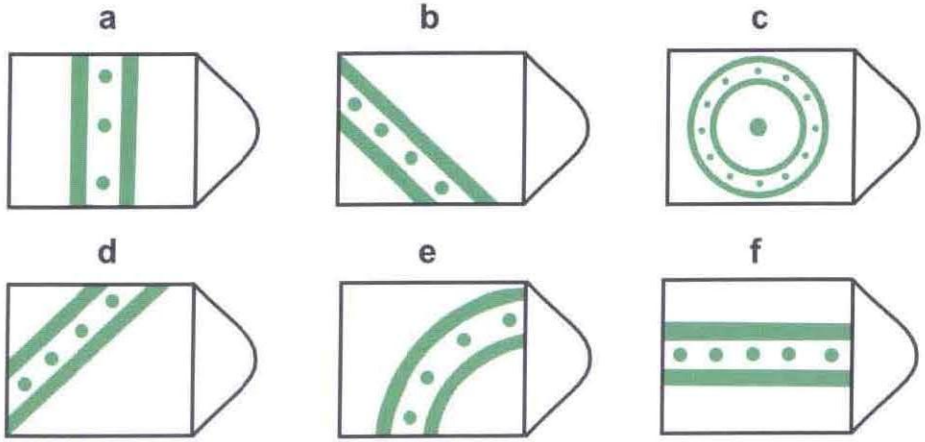

EK5

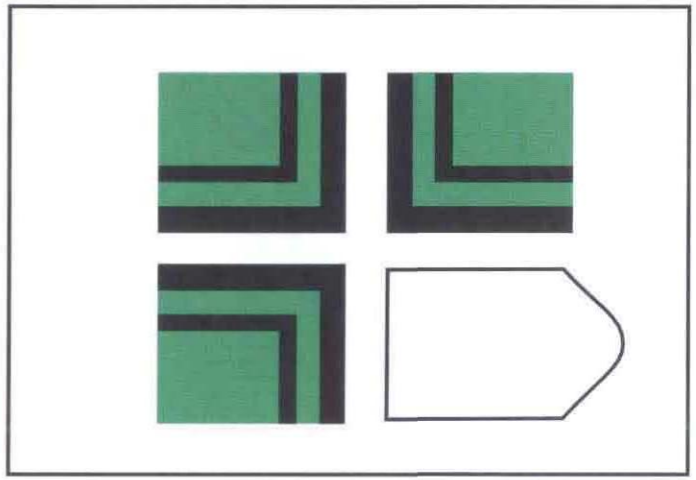

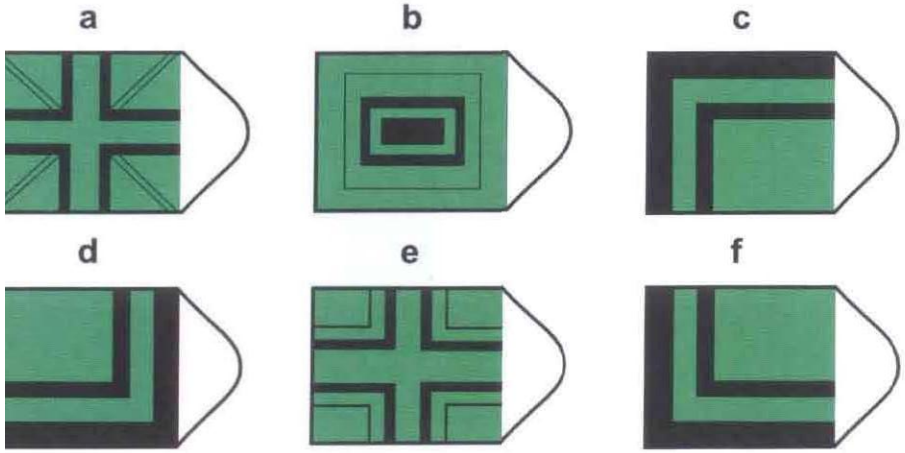

EK6

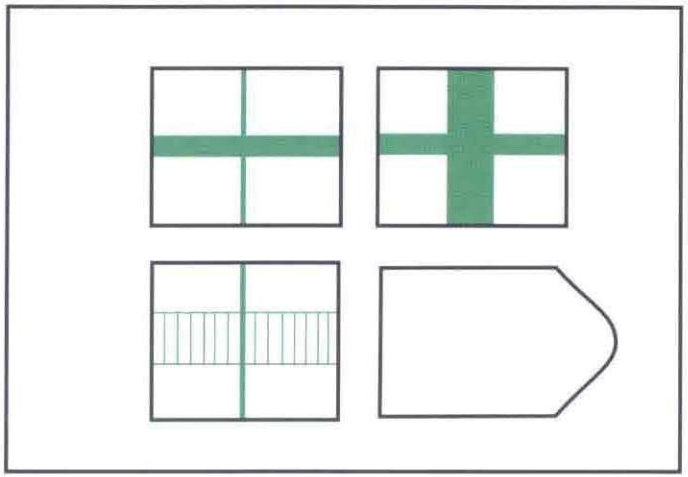

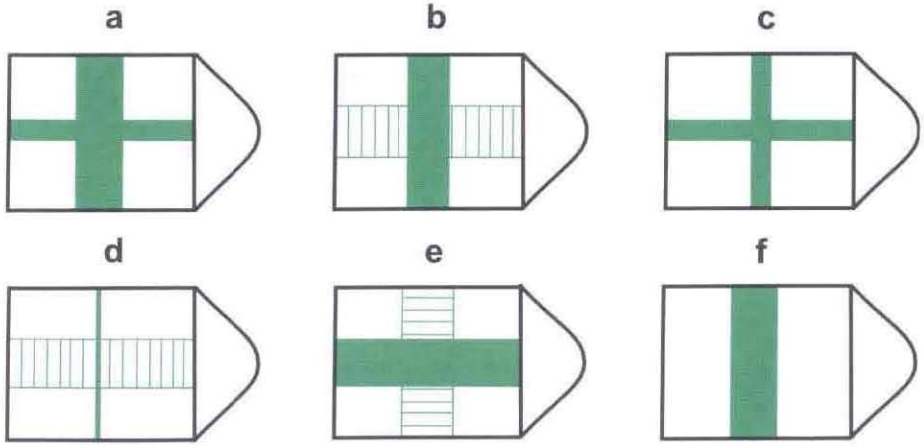

EK7

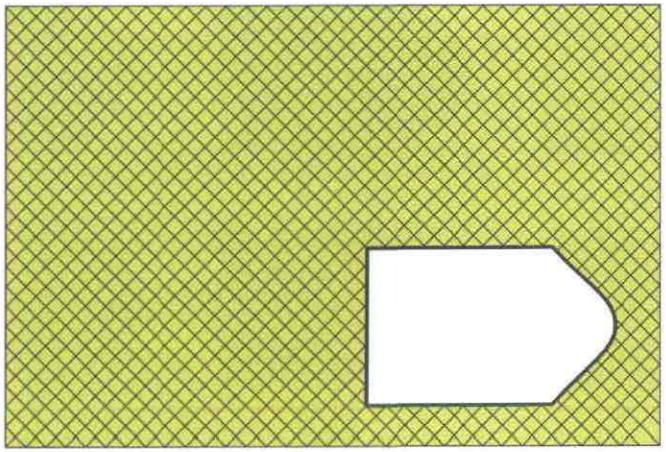

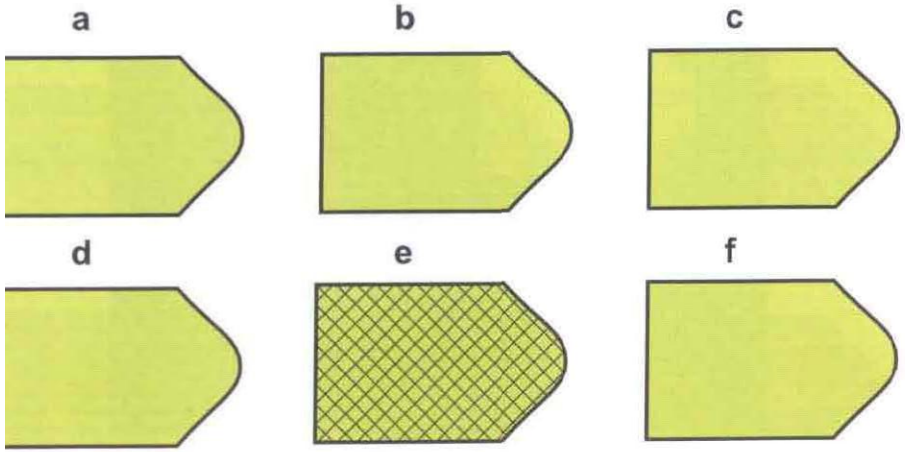

EK8

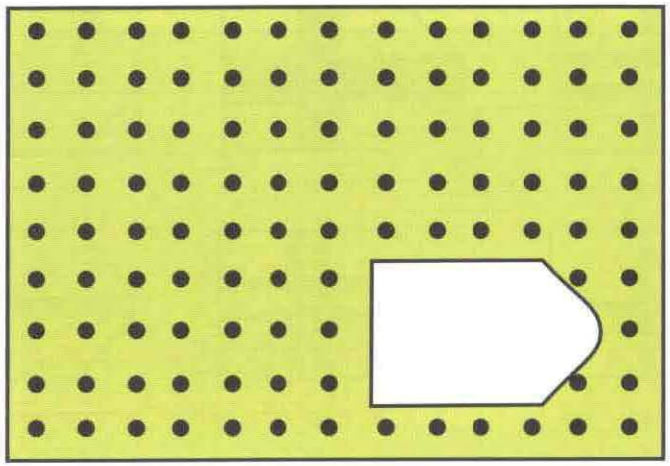

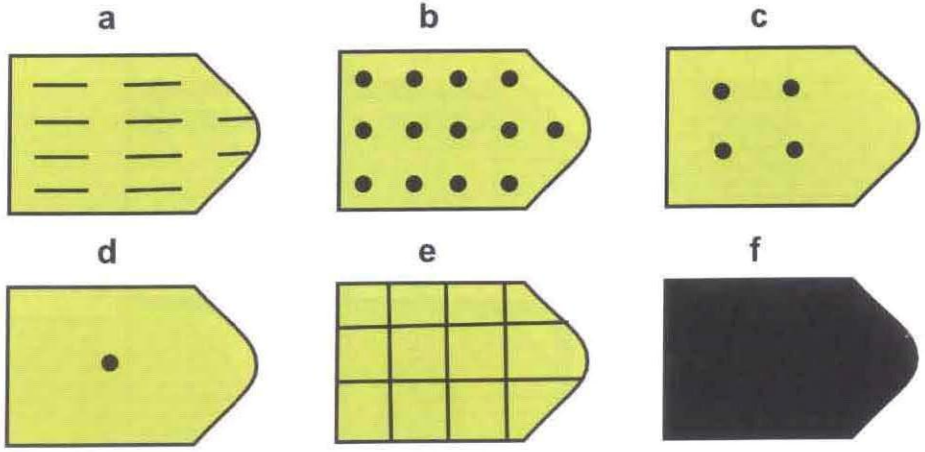

EK9

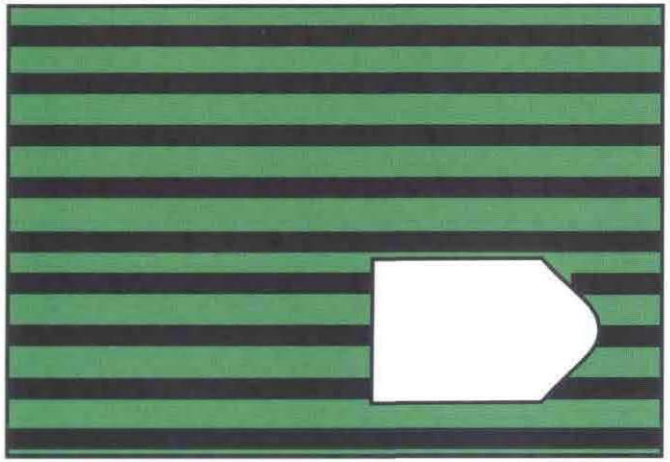

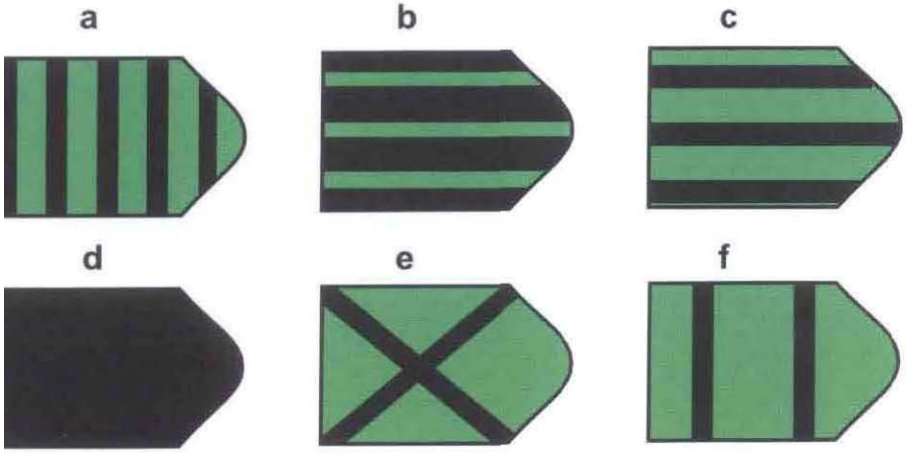

EK10

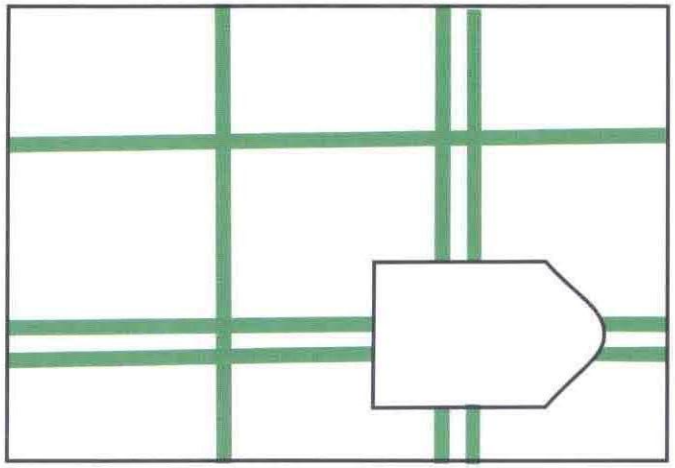

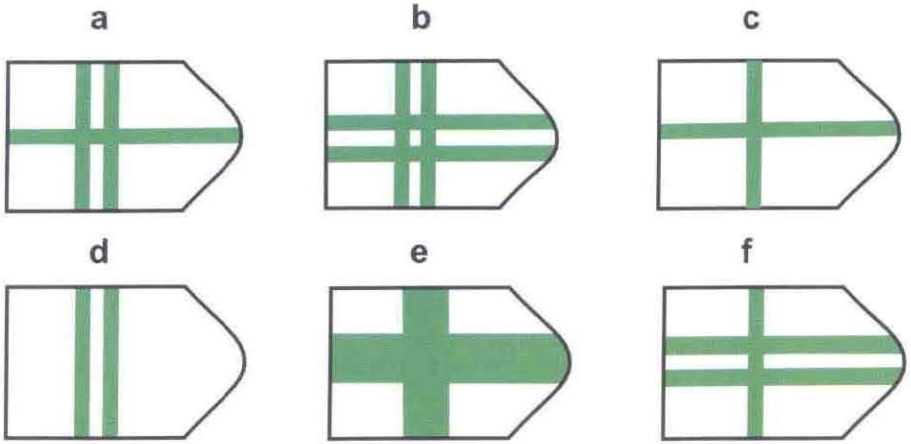

EK11

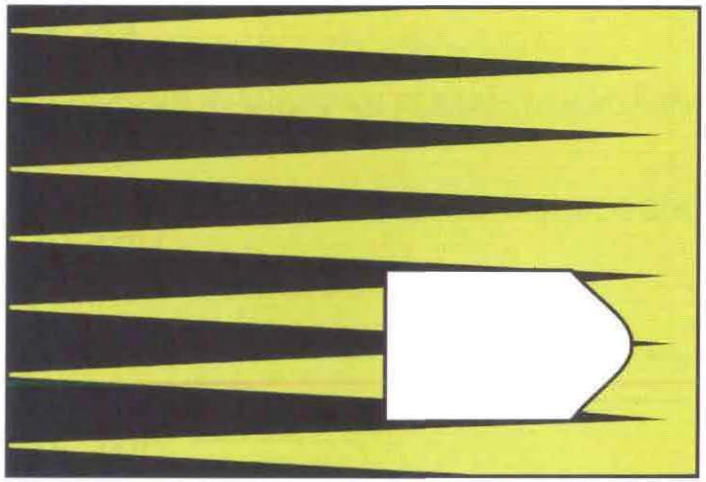

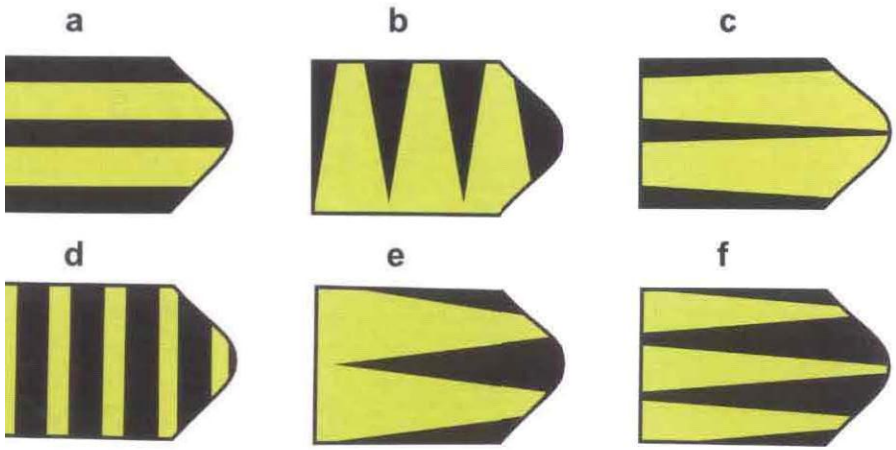

EK12

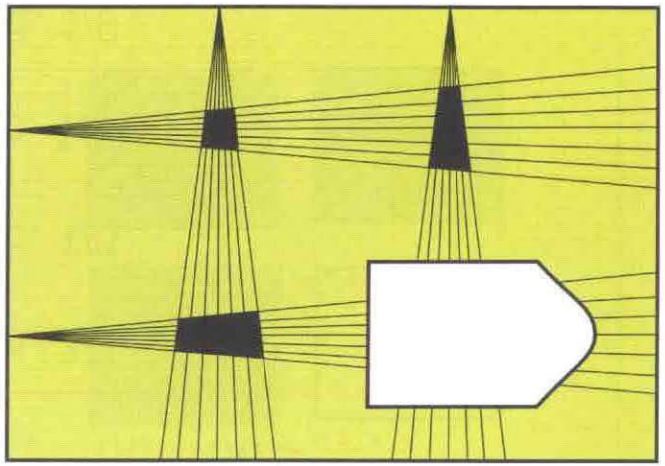

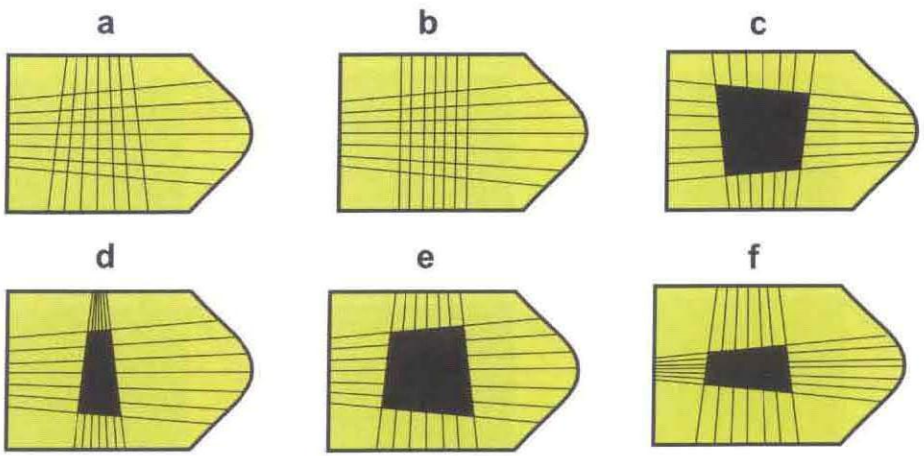

EK13. 49 - 23 = . . .

a. 25

b. 26

c. 27

EK14. 267 + 112 - 189 = . . .

a. 180

b. 188

c. 190

EK15. (8 + 9)*3 = . . .

a. 34

b. 45

c. 51

EK16. 56/84 = . . .

a. 4/7

b. 2/3

c. 3/4

d. 5/6

EK17. 1/3 - 1/6 = . . .

a. 2/3

b. 1/3

c. 1/6

d. 1/9